


# Écriture chiffrée des nombres

## 2ème partie




Clique sur la collection qui représente le nombre cible .

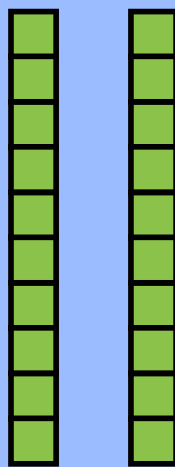


10


**A**



**B**




**C**



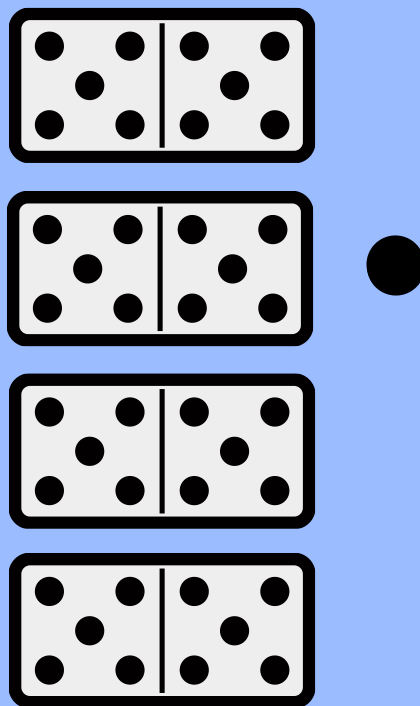
Clique sur la collection qui représente le nombre cible .

 14


A



B



C

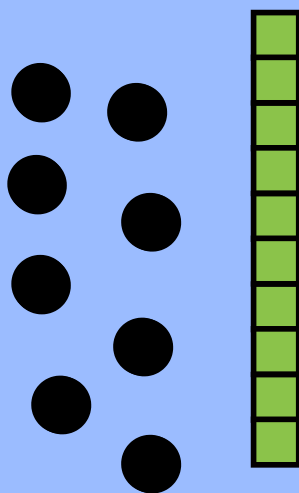


Clique sur la collection qui représente le nombre cible .

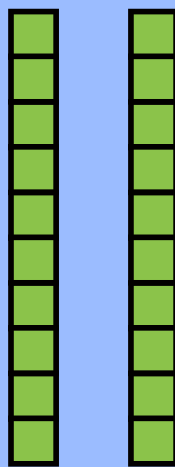


19

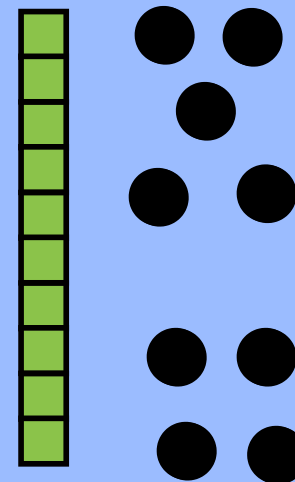
A



B



C


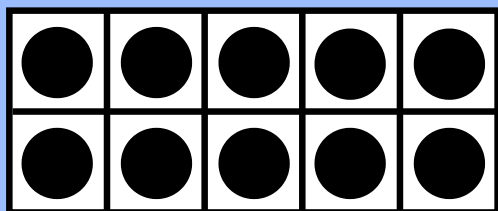


Clique sur la collection qui représente le nombre cible .


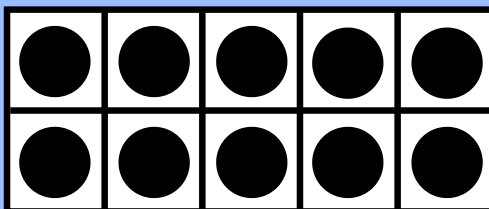


21

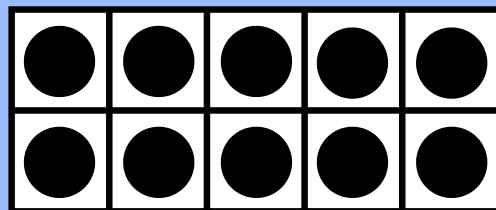
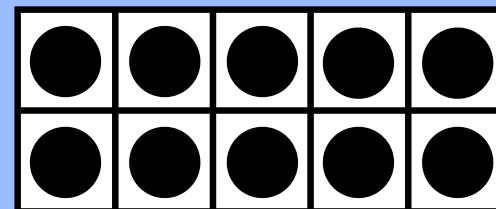
**A**



**B**




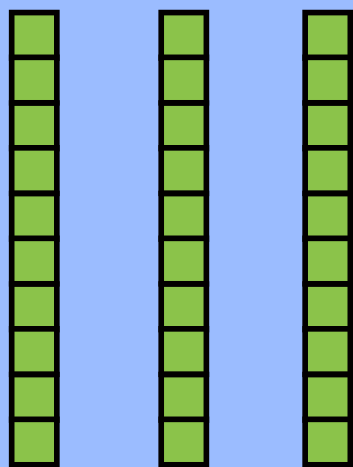
**C**




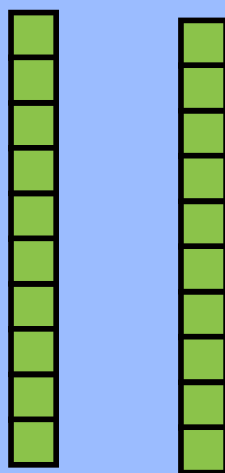
Clique sur la collection qui représente le nombre cible .

 23


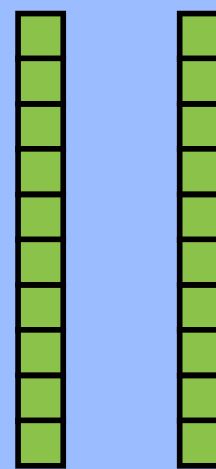
**A**



**B**



**C**



Clique sur la collection qui représente le nombre cible .

 35

**A**

10

10

10



**B**

10

10


10

**C**

10

10

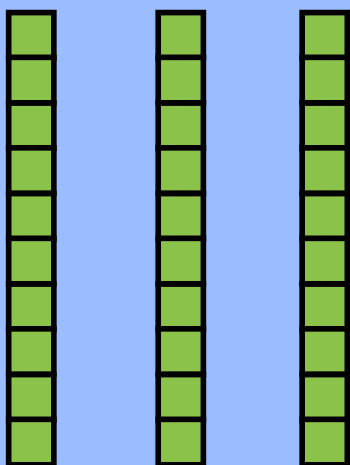
10



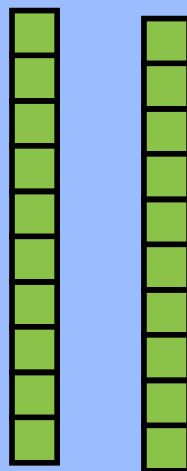
Clique sur la collection qui représente le nombre cible .

 30


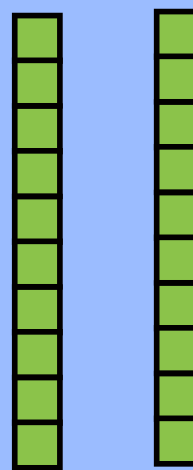
**A**



**B**




**C**







Clique sur la collection qui représente le nombre cible .

 40

**A**



**B**



**C**

