Dessine ce qui manque comme dans l'exemple:

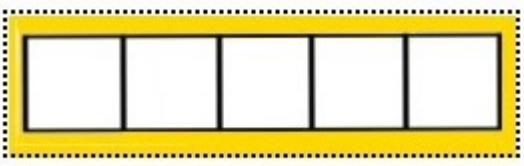

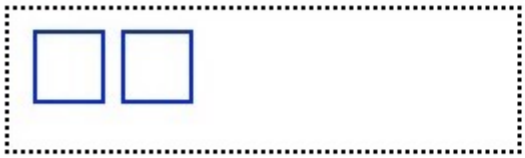

5 + 2 = 7

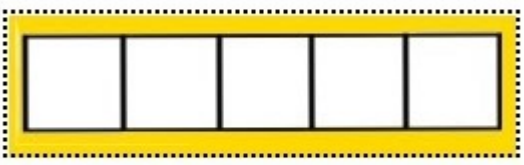

5 + ... = 9

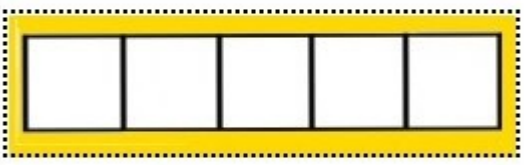

5 + ... = 8

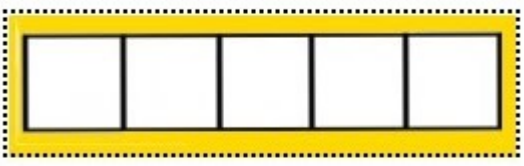

5 + ... = 10

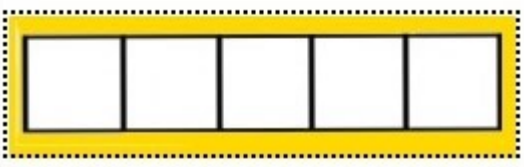

5 + ... = 6