Dessine ce qui manque comme dans l'exemple:

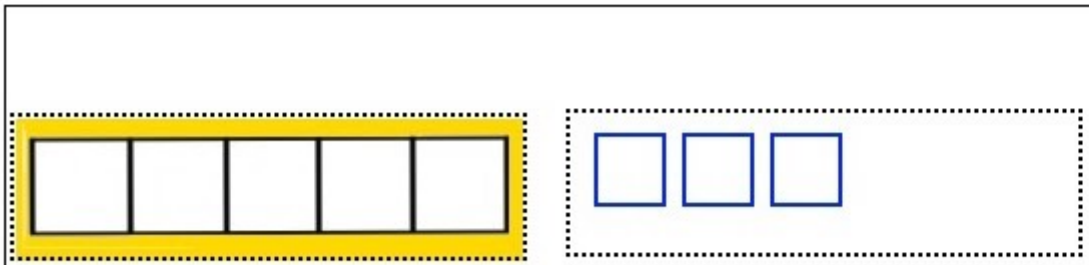

5 + 3 = 8

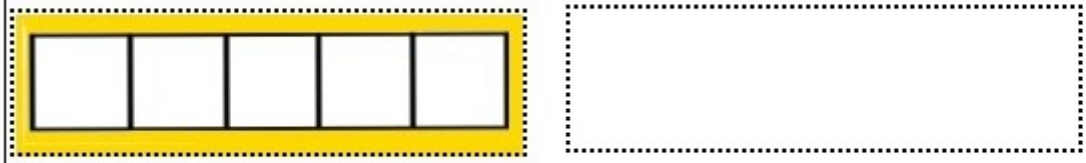

5 + ... = 6

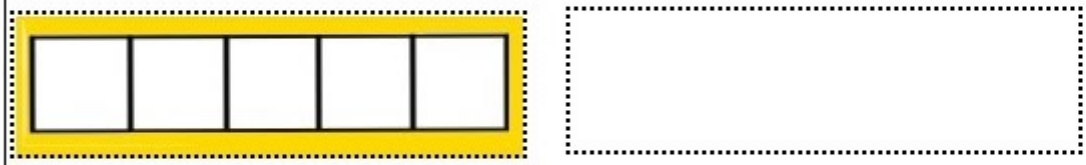

5 + ... = 9

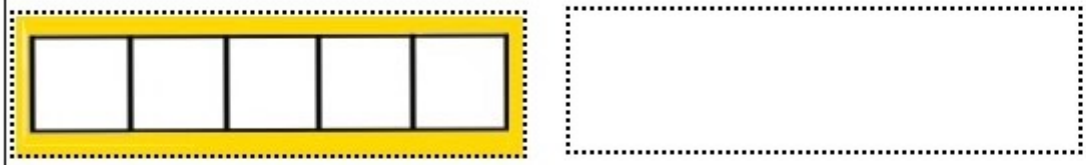

5 + ... = 7

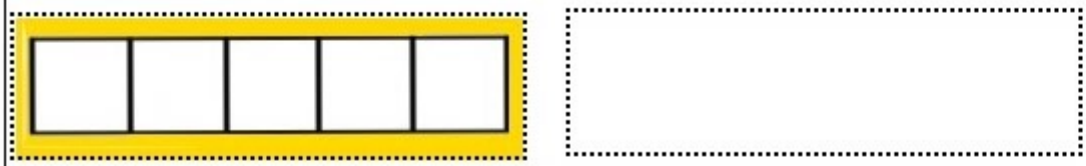

5 + ... = 10