Mathématiques

1)

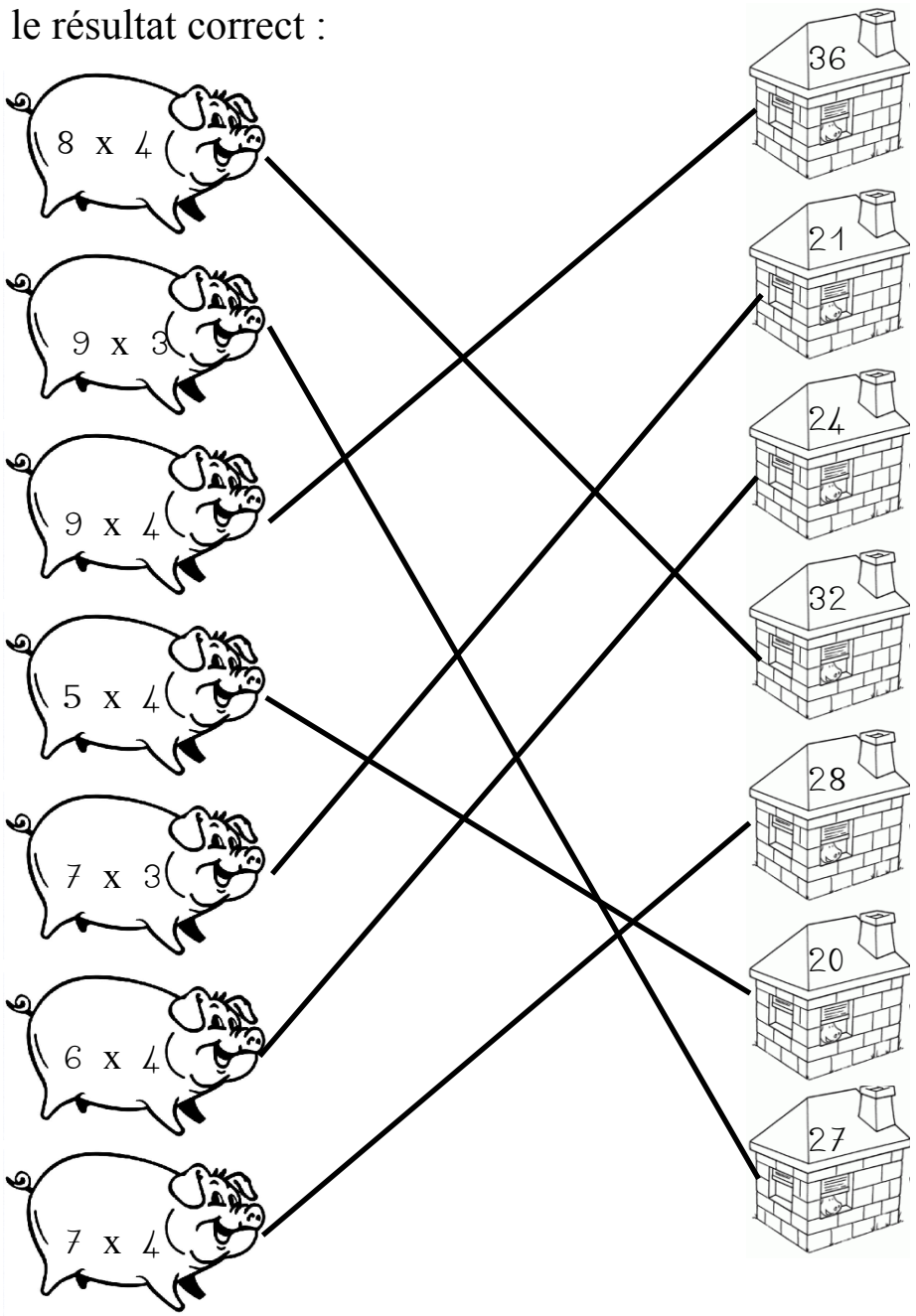

Aide chaque cochon à rejoindre sa maison qui a le résultat correct :

2) Colorie le nombre de cases correct puis écris le résultat :

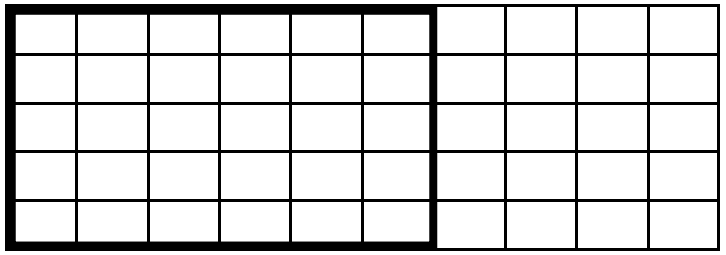

6 x 5 = 30

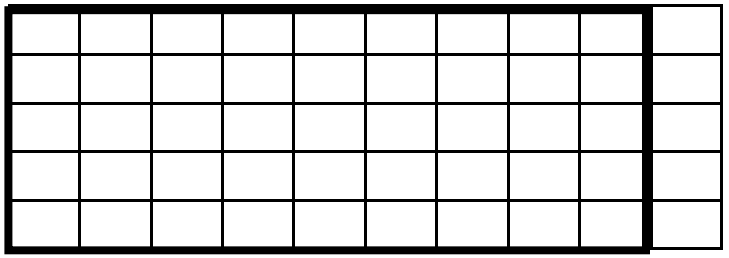

9 x 5 = 45

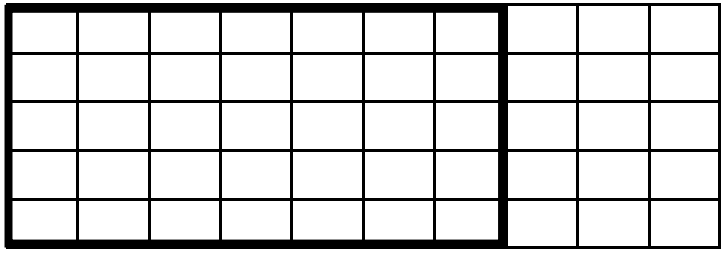

7 x 5 = 35

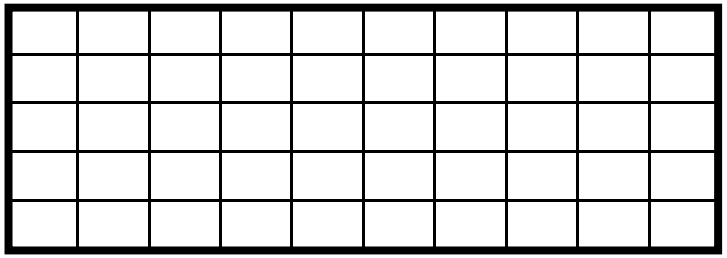

10 x 5 = 50

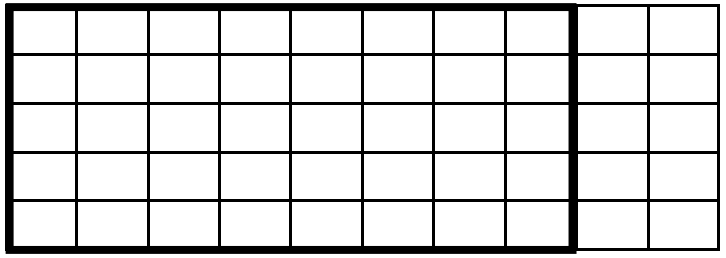

8 x 5 = 40