Prénom : ..... Date : .....

3 Complète les familles de nombres.

a)

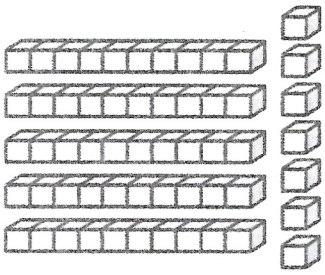

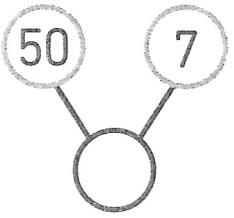

b)

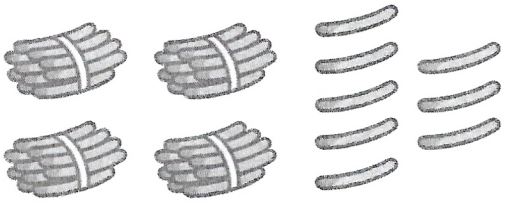

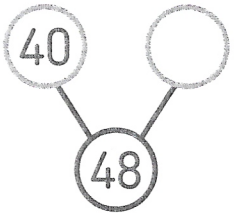

c)

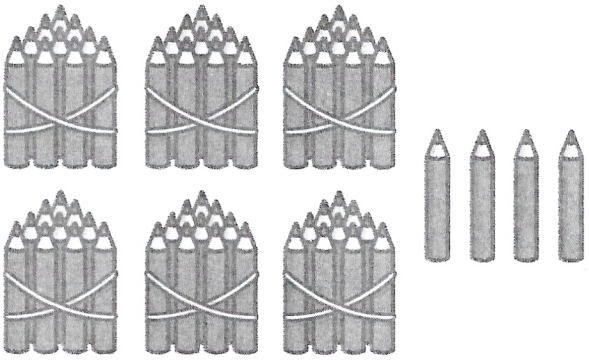

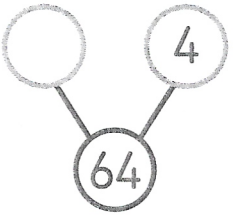

4 Relie.

41

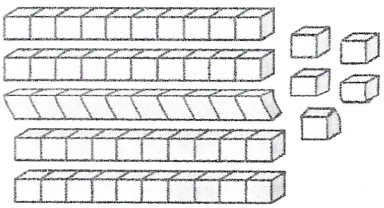

7 et 40

1 de plus que 59

soixante

47

1 de plus que 48

55

© La Librairie des Écoles 2019

Prénom : ..... Date : .....

Séance 75 Comptons en faisant des groupes de 10

1 Entoure des groupes de 10.
Compte puis complète.

a)

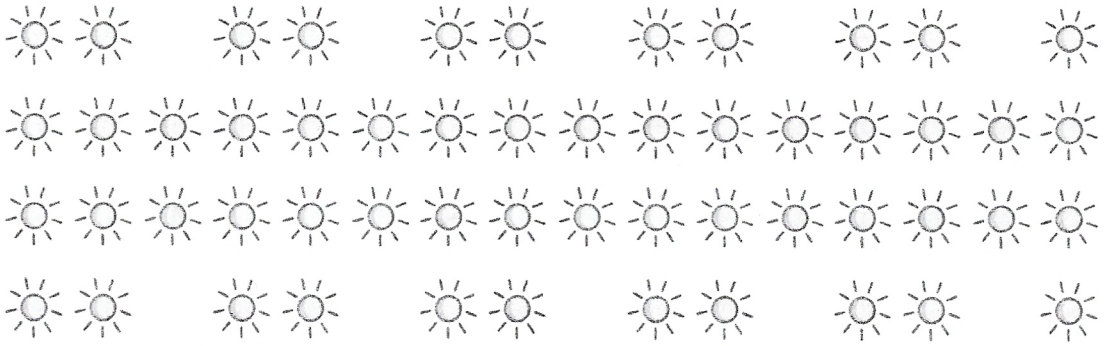

b)

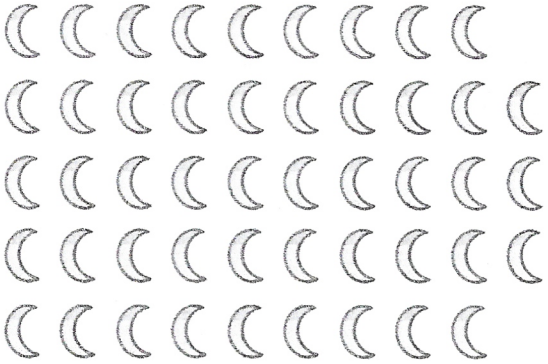

c)

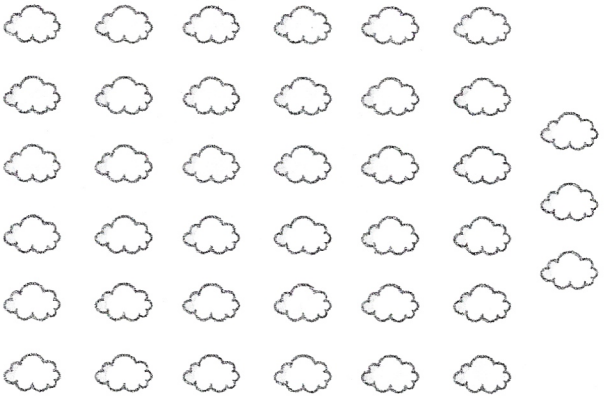

d)

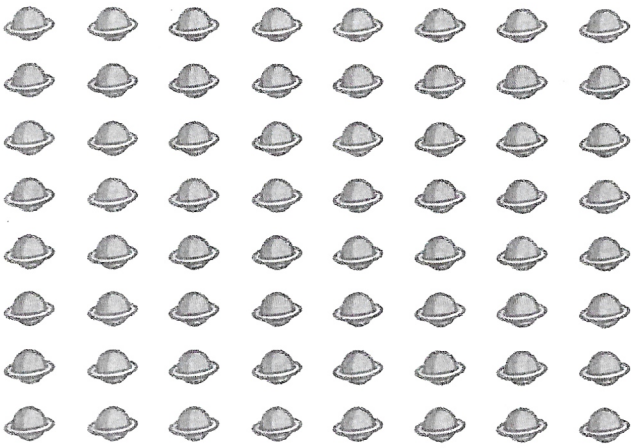

© La Librairie des Écoles 2010