Prénom : ..... Date : .....

Séance 91 Soustrayons des dizaines et des unités

1 Soustrais sur la bande numérique.

a)

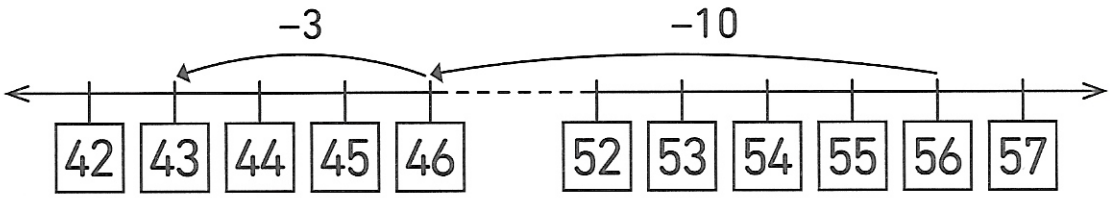

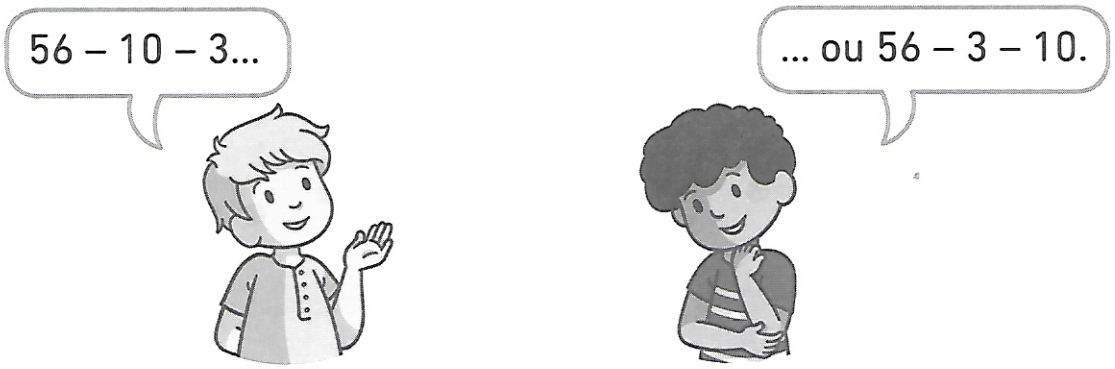

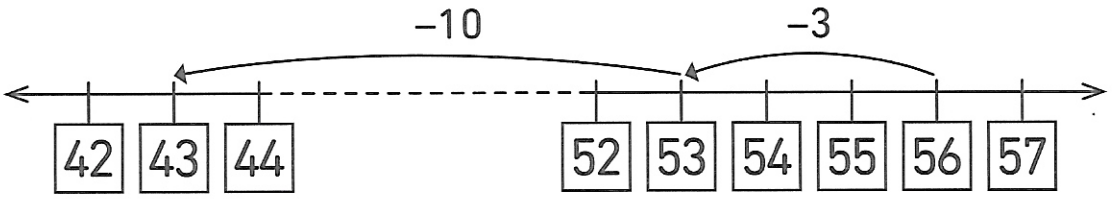

56 – 13 = ☐

b)

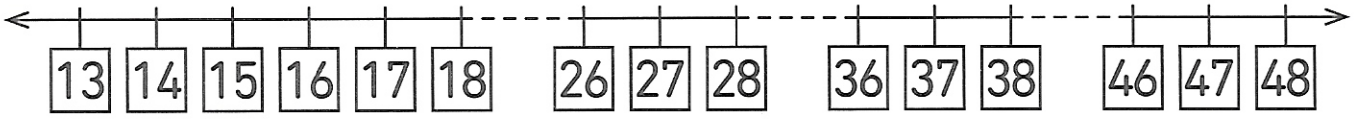

47 – 32 = ☐

c)

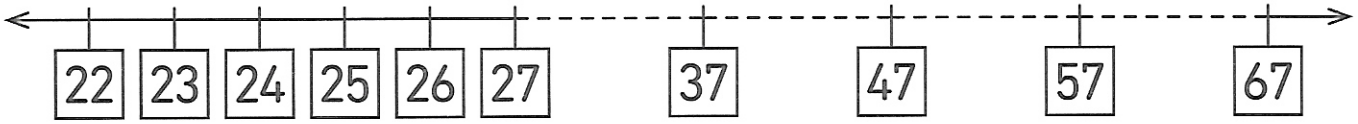

67 – 45 = ☐

© La Librairie des Écoles 2019