Prénom : ..... Date : .....

Séance 41 Solides et figures

1 Dessine un point rouge sur un sommet de chaque solide.

Colorie en vert une face de chaque solide.

a)

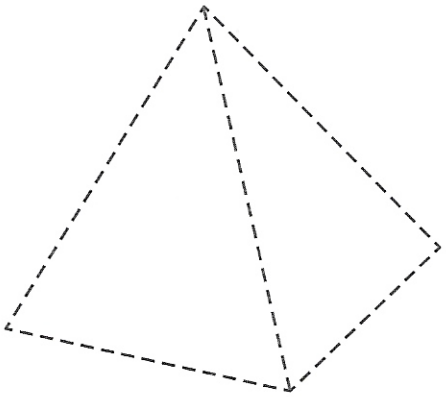

b)

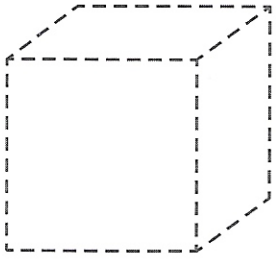

c)

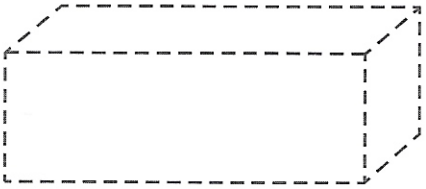

d)

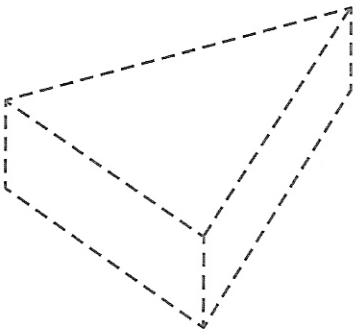

© La Librairie des Écoles 2019