Prénom : ..... Date : .....

3 his

2

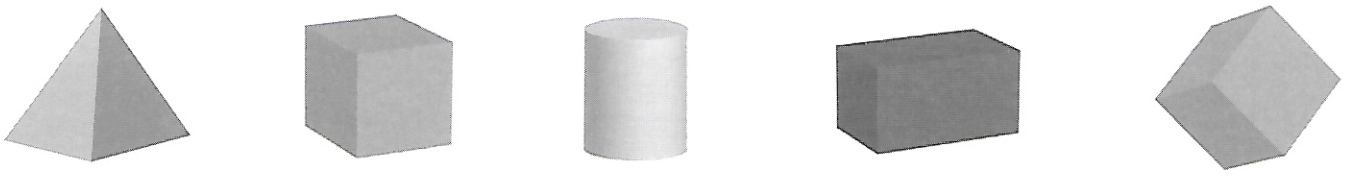

a) Entoure les cubes.

b)

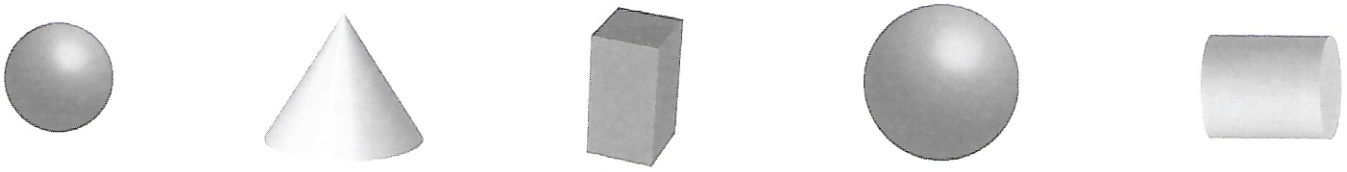

Entoure les boules.

c)

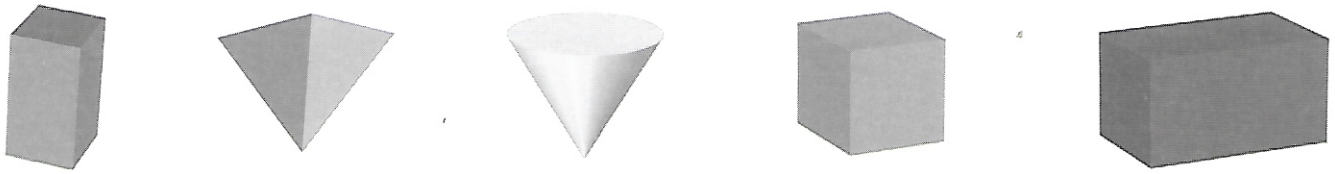

Entoure les pavés droits.

d)

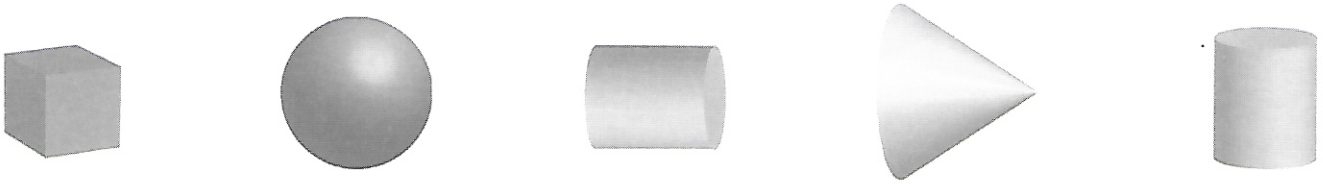

Entoure les cylindres.

e)

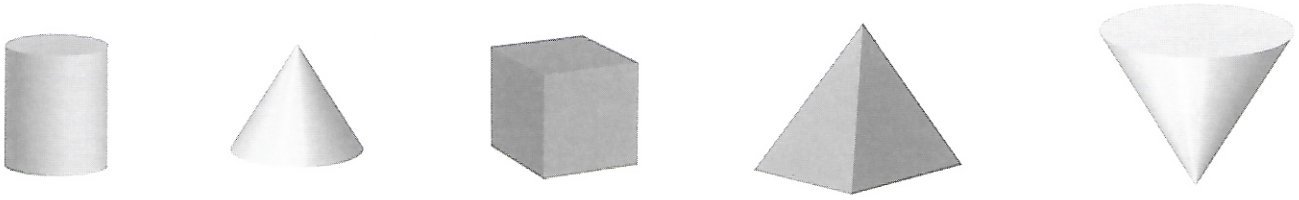

Entoure les cônes.

f)

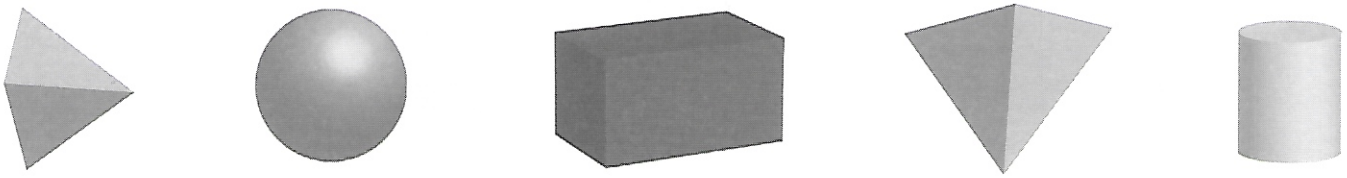

Entoure les pyramides.

© La Librairie des Écoles 2019