Prénom : ..... Date : .....

Séance 101 Les nombres de 70 à 100

1

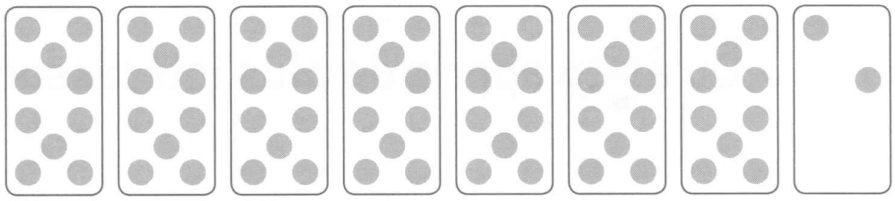

Observe l'exemple puis complète.

Exemple

72

soixante-douze

a)

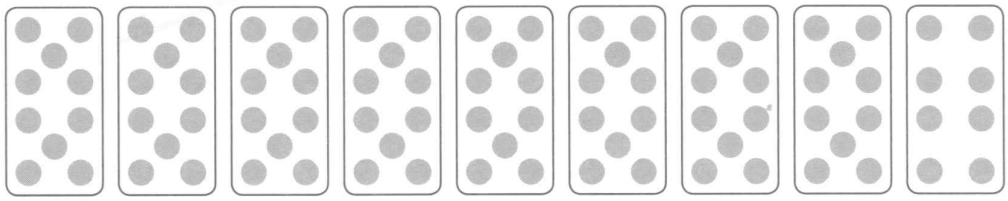

b)

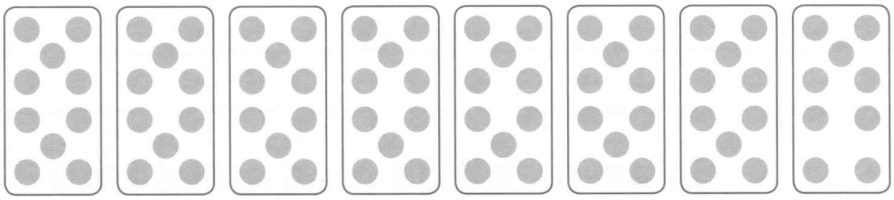

c)

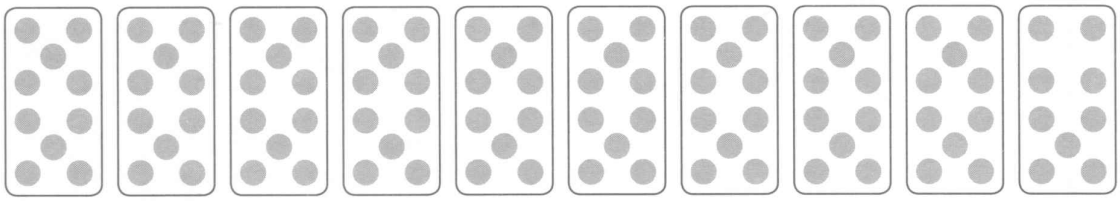

2 a) Quel nombre vaut 10 de moins que 99 ?

b) Quel nombre vaut 1 de plus que 99 ?

© La Librairie des Écoles 2019