Prénom : ..... Date : .....

Séance 56 Additionnons en décomposant le plus grand nombre

1 Additionne.

a)

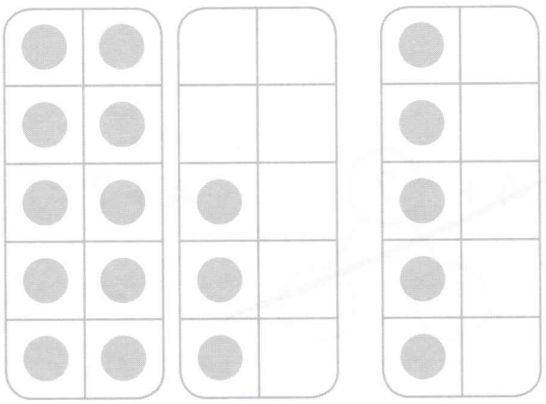

13 + 5 = ☐

b)

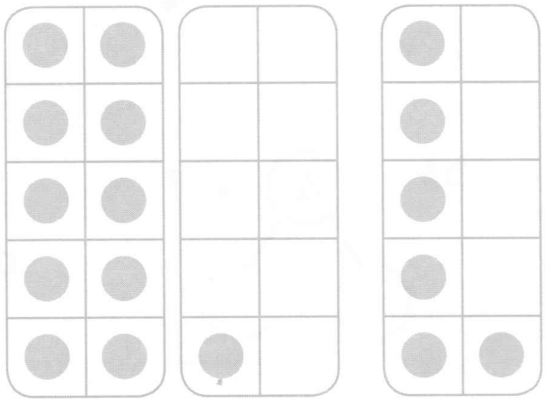

11 + 6 = ☐

c)

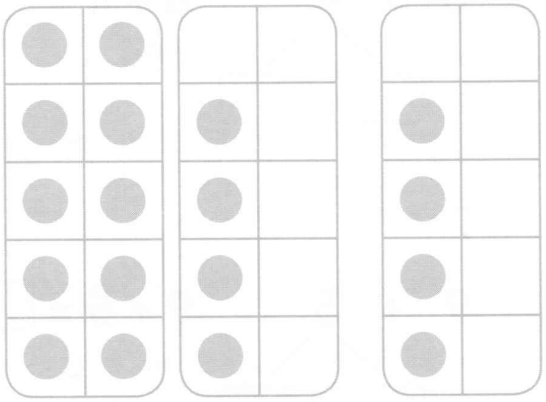

14 + 4 = ☐

d)

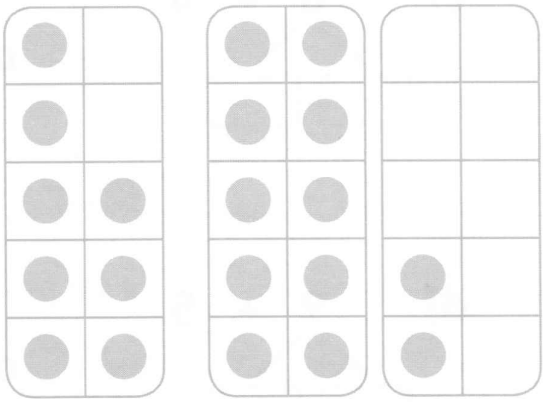

8 + 12 = ☐

e)

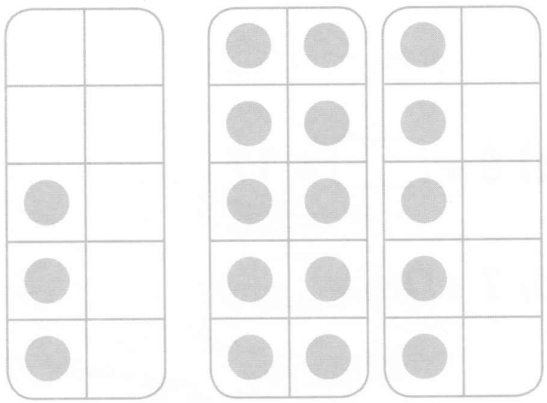

3 + 15 = ☐

f)

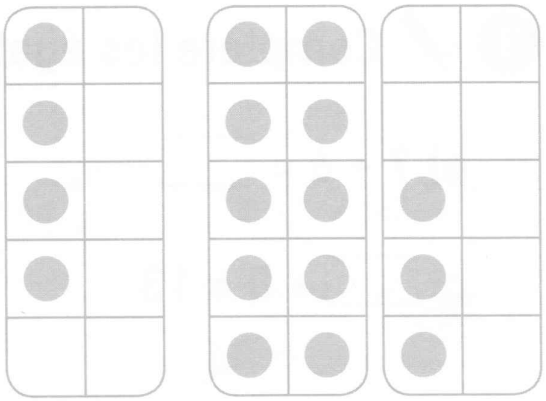

4 + 13 = ☐

© La Librairie des Écoles 2019