Prénom : ..... Date : .....

4 a)

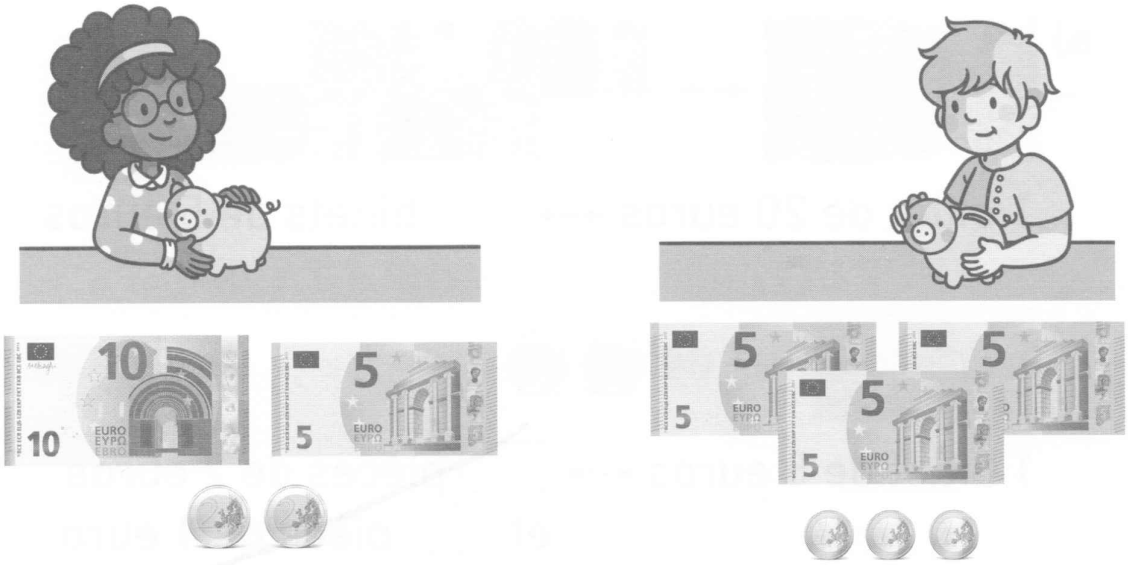

Quelle somme d'argent chaque enfant a-t-il ?

Adèle a ☐ €.

Maël a ☐ €.

b) Quel enfant a le plus d'argent ? _____

5 Complète pour faire la bonne somme d'argent.

	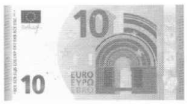	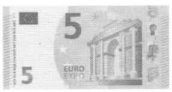	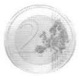	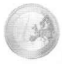
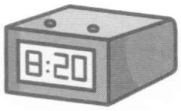 9 €	0	1	2	0
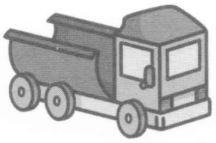 24 €				
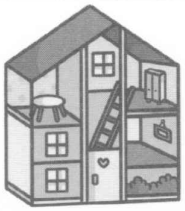 45 €				

© La Librairie des Écoles 2019