Prénom : ..... Date : .....

Séance 110 Explorons

1 Dessine deux façons différentes d'obtenir 50 c.

50 c	50 c	50 c
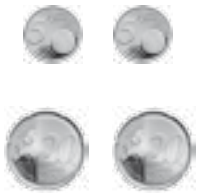		

2 a) Dessine trois façons différentes d'obtenir 30 €.

30 €	30 €	30 €

b) Maël n'a ni billets de 5 €, ni billets de 20 €.
De combien de billets a-t-il besoin pour faire 30 euros ? ☐

© La Librairie des Écoles 2017